Name _____ Date _____

Most and least

Circle the set with the most items in it.

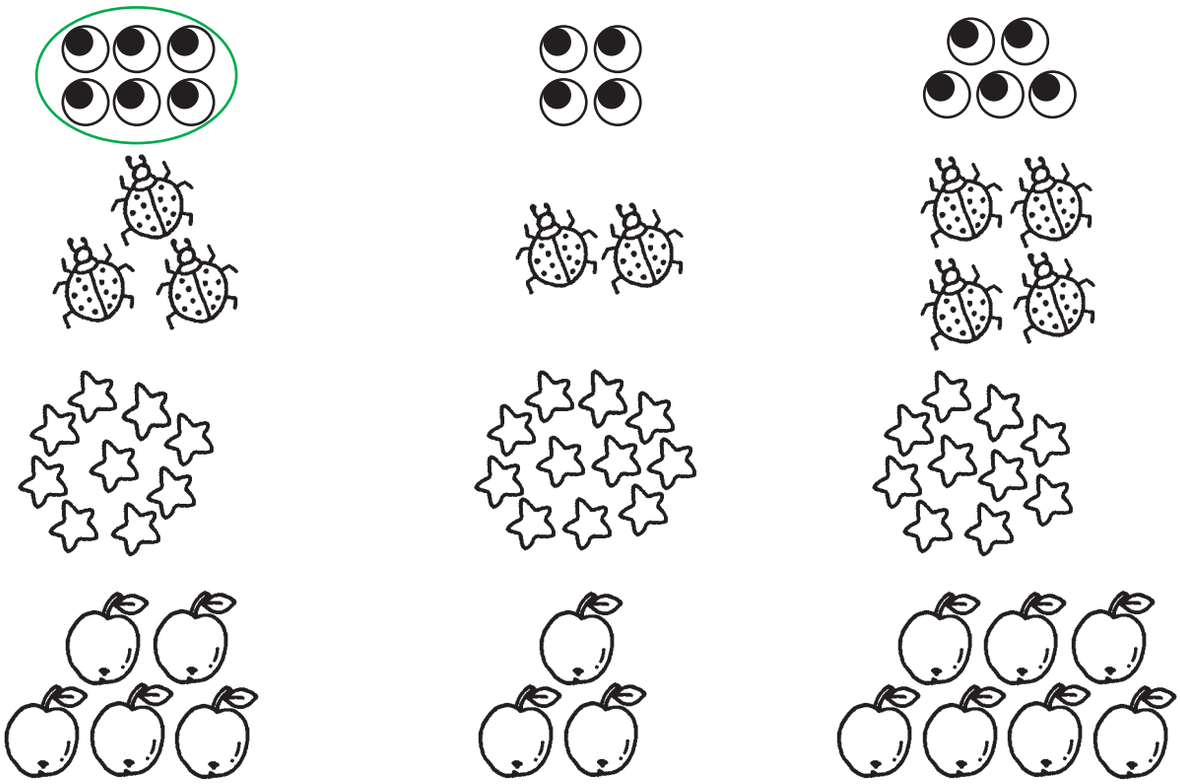

Circle the set with the least items in it.

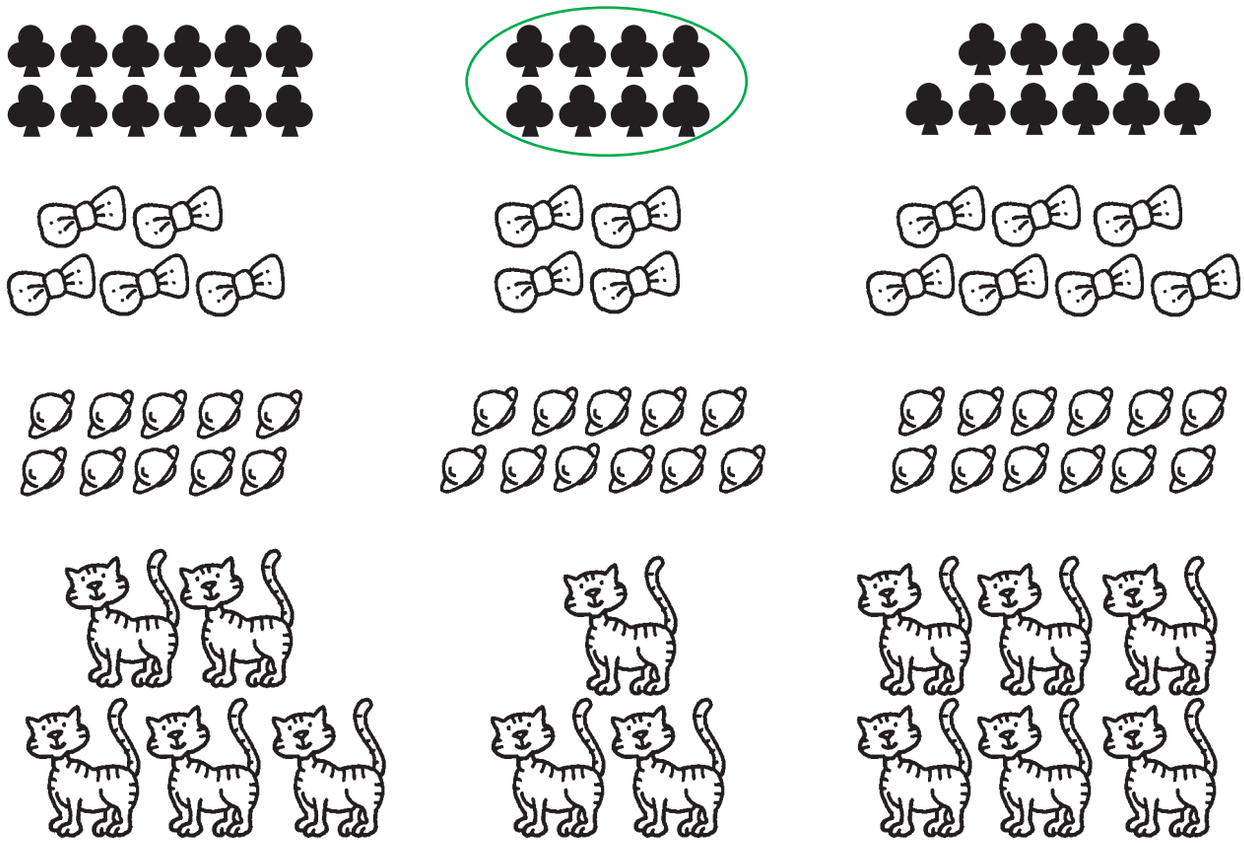

© 2003 Dorling Kindersley Limited

Answer Key

Most and least

Circle the set with the most items in it.

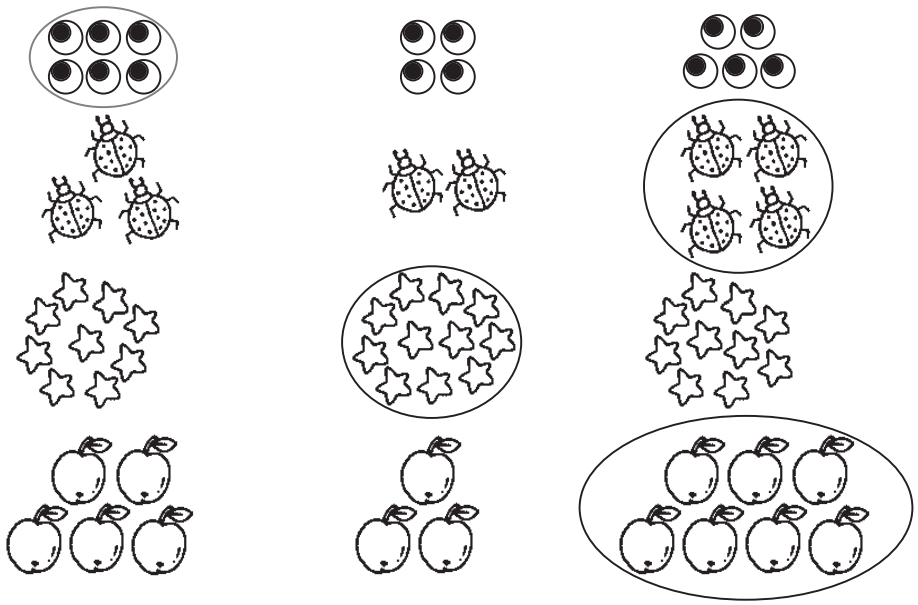

Circle the set with the least items in it.

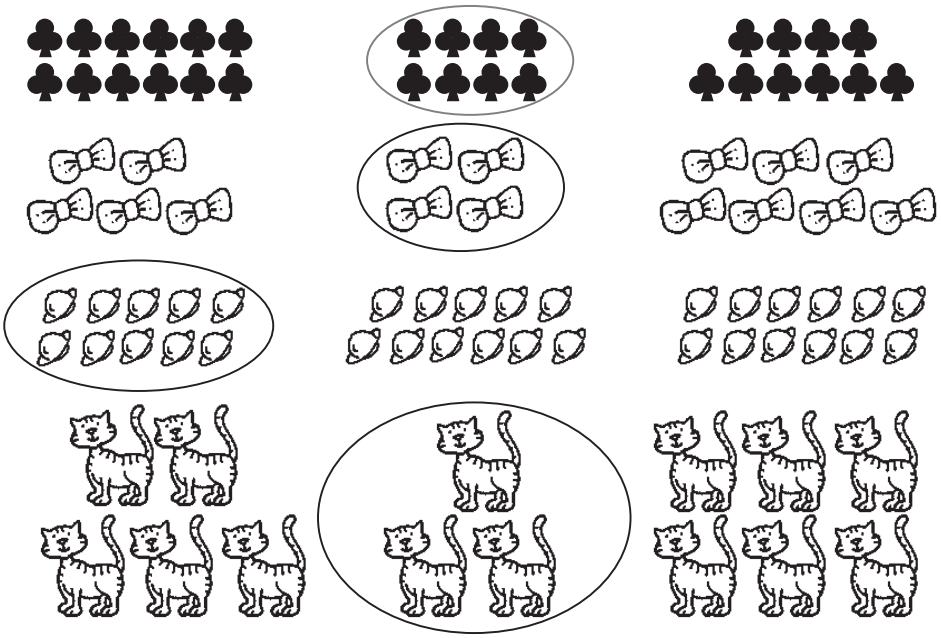

Children might need to count each set individually to find out which of three sets of items has the most or the least. Children can use counters, if necessary.

© 2003 Dorling Kindersley Limited